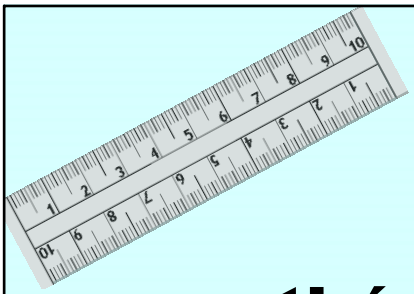
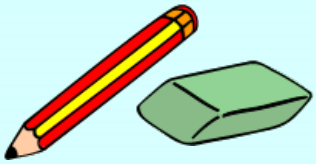
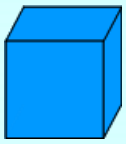

mathématiques 10e année

le mardi 28 novembre 2023

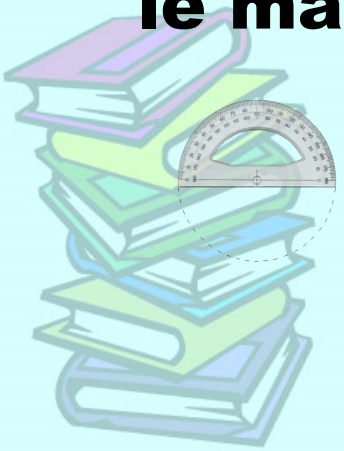

Mme Barton

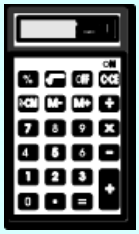

mai 30-10:05

Géométrie, Mesure, Finances 10

But: Géométrie - G5

Démontrer sa compréhension des angles, y compris les angles aigus, droits, obtus, plats et réflexes en : dessinant, répliquant et construisant, divisant en deux parties égales et en résolvant des problèmes.

mai 31-08:43

Géométrie, Mesure, Finances 10

But: Géométrie - G4

Résoudre des problèmes portant sur des lignes parallèles, perpendiculaires et transversales et sur les paires d'angles formés entre elles.

mai 31-08:43

Les angles et les droites

mai 30-10:06

Les angles et les droites

Vocabulaire nécessaire

mai 30-10:06

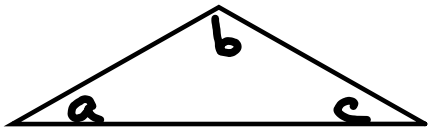

La somme des angles d'un <u>triangle</u> est

<u>180 degrés</u>.

$$a + b + c = 180^\circ$$

mai 28-16:26

La somme des angles d'un <u>quadrilatère</u> est

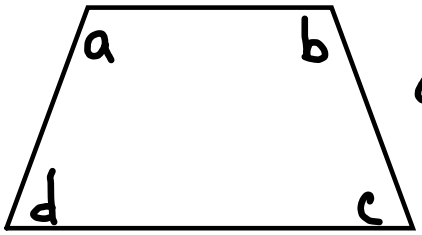

<u>360 degrés</u>.

$a + b + c + d = 360°$

mai 28-16:26

La somme des angles d'un <u>triangle</u> est <u>180 degrés</u>.

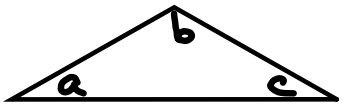

$a + b + c = 180°$

La somme des angles d'un <u>quadrilatère</u> est <u>360 degrés</u>.

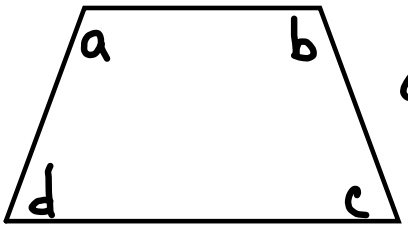

$a + b + c + d = 360°$

mai 28-16:26

Les angles

Type d'angle	Mesure	Exemple
_____	entre 0 et 90 degrés	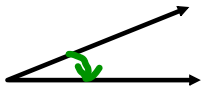
_____	90 degrés	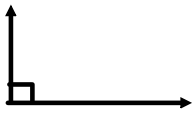
_____	entre 90 et 180 degrés	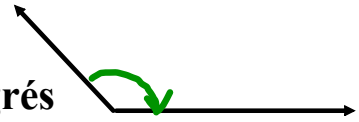
_____	180 degrés	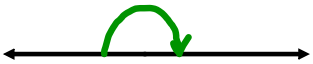
_____ (ou _____)	entre 180 et 360 degrés	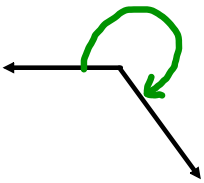

mai 23-12:20

Les angles

Type d'angle	Mesure	Exemple
angle aigu	entre 0 et 90 degrés	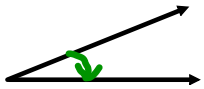
angle droit	90 degrés	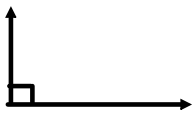
angle obtus	entre 90 et 180 degrés	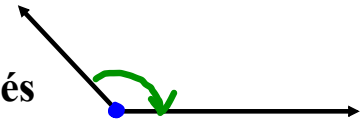
angle plat	180 degrés	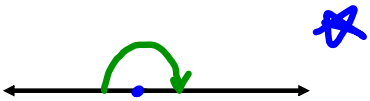
angle rentrant (ou angle réflexe)	entre 180 et 360 degrés	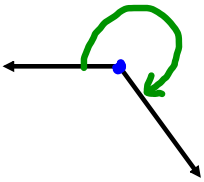

mai 23-12:20

Les angles

angles opposés

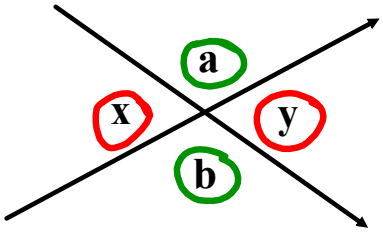

les angles opposés sont toujours égaux

angle x = angle y

angle a = angle b

mai 23-19:35

Les angles

angles complémentaires

deux angles qui ont
une somme de 90o

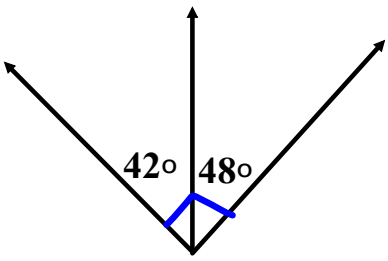

ou

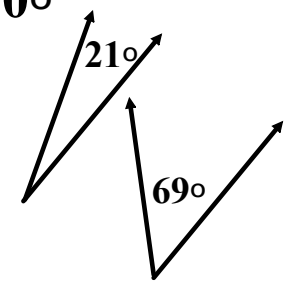

mai 23-19:45

Les angles

angles supplémentaires

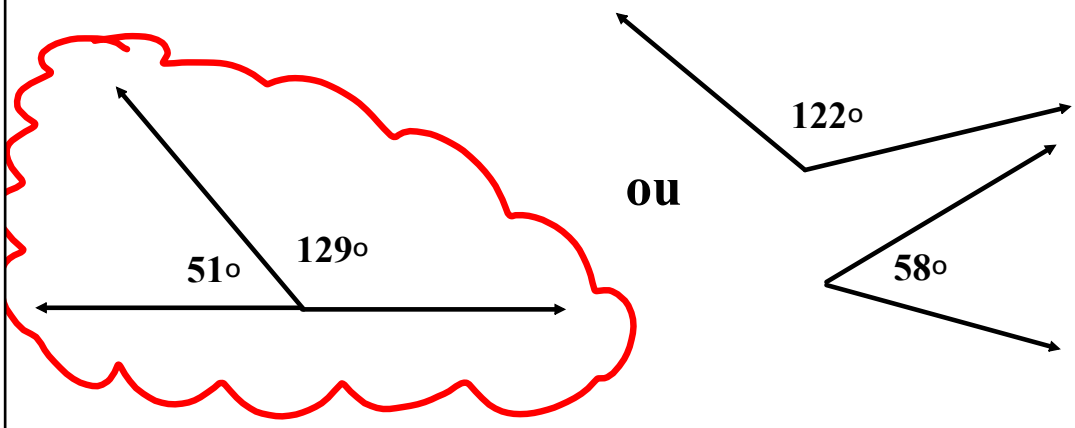

deux angles qui ont une somme de 180°

mai 23-19:51

Bissection veut dire "division en deux parties égales"

mai 30-10:00

Les angles

la bissectrice d'un angle

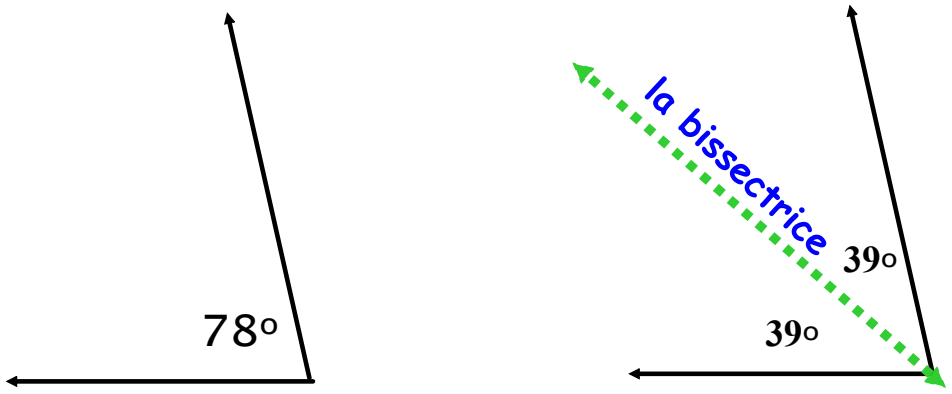

segment de droite qui sépare un angle en deux parties égales

mai 23-19:51

Exercices

Les angles

Page # 1

Questions

1 à 5

mai 30-10:13

Exercices PAGE #1

1. Classe les angles suivant qu'ils sont opposés, complémentaires ou supplémentaires.

a.

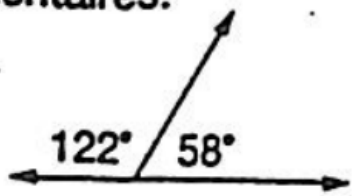

b.

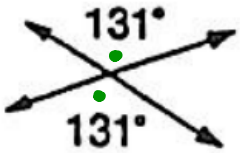

c.

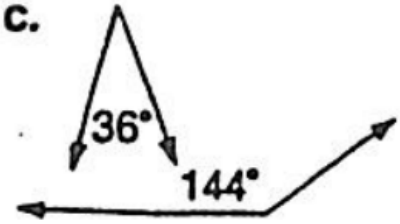

d.

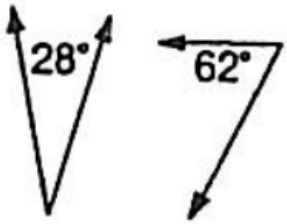

nov. 25-09:18

Réponses - Exercices - Page # 1

Question 1.

a) supplémentaires
b) opposés
c) supplémentaires
d) complémentaires

mai 30-10:09

2.

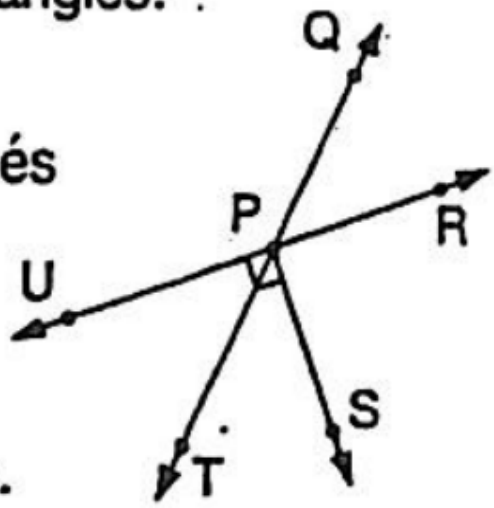

Nomme l'angle ou les angles.

a. droit b. plat

c. rentrant d. opposés

e. complémentaires

f. supplémentaires

3.

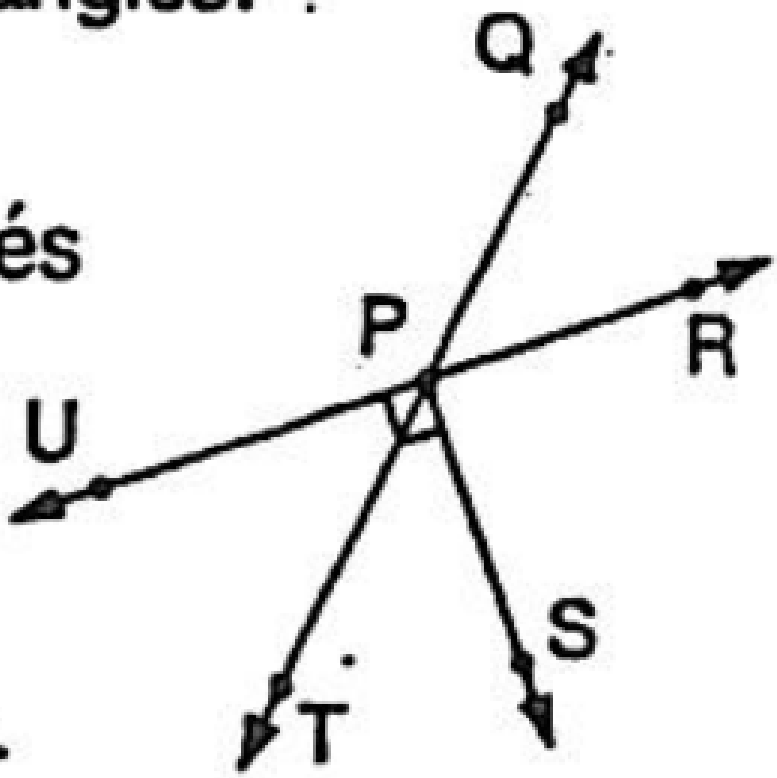

Reproduis et complète.

nov. 25-09:19

angles.

sés

e.

nov. 25-09:19

Question 2.

a) angle droit - ∠SPU et ∠RPS
b) angle plat - ∠UPR ou ∠QPT
c) angle rentrant - ∠RPQ ou ∠SPR
d) angles opposés - ∠QPR et ∠UPT } ∠UPQ et ∠TPR
e) angles complémentaires - ∠SPT et ∠TPU
f) angles supplémentaires - ∠UPQ et ∠QPR
- ∠UPQ et ∠TPU

mai 30-10:11

3. Reproduis et complète.

	Angle	Complément	Supplément
a.	40°	50°	140°
b.	72°		
c.	16°		
d.	90°		
e.	100°		
f.		20°	
g.			120°
h.			45°

nov. 25-09:28

Question 3.

Angle	Complément	Supplément
40°	50°	140°
72°	18°	108°
16°	74°	164°
90°	0°	90°
100°	----	80°
70°	20°	110°
60°	30°	120°
135°	----	45°

nov. 25-09:28

4. Combien mesurent les angles inconnus ?

a.

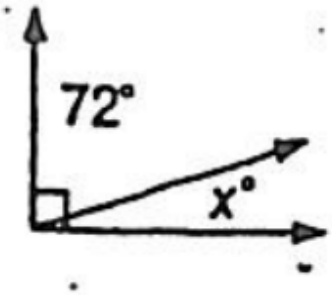

b.

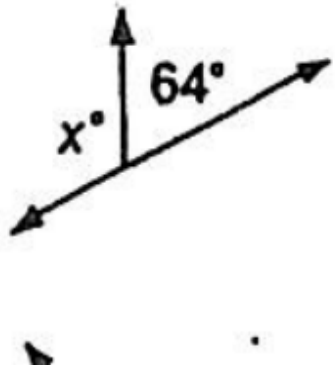

nov. 25-09:29

4. Combien mesurent les angles inconnus ?

a.

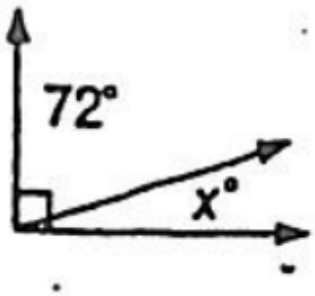

$x^\circ = 18^\circ$

angles complémentaires

b.

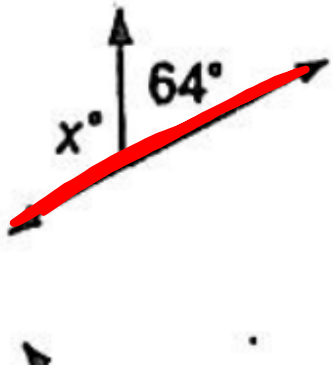

$x^\circ = 116^\circ$

angles supplémentaires

nov. 25-09:29

c.

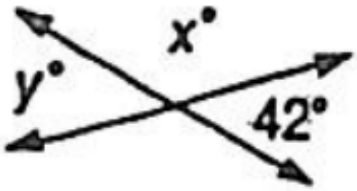

d.

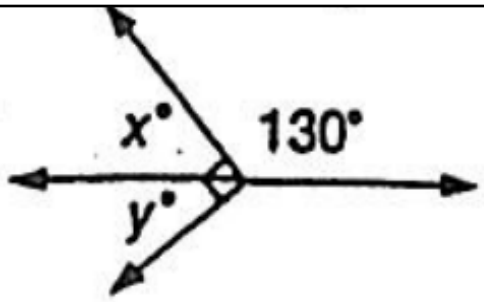

nov. 25-09:29

c.

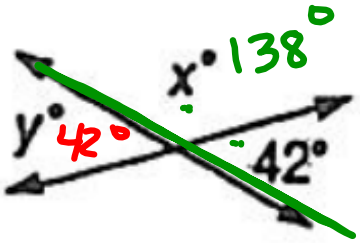

d.

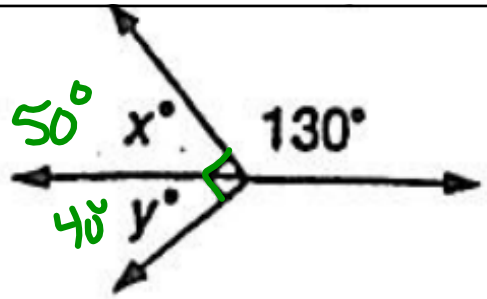

$y^\circ = 42^\circ$

$x^\circ = 138^\circ$

$x^\circ = 50^\circ$

$y^\circ = 40^\circ$

nov. 25-09:29

e.

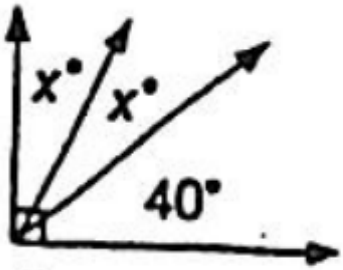

f.

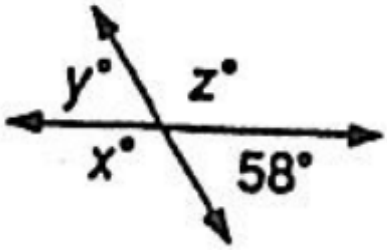

nov. 25-09:30

e.

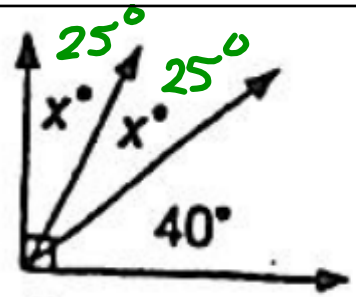

f.

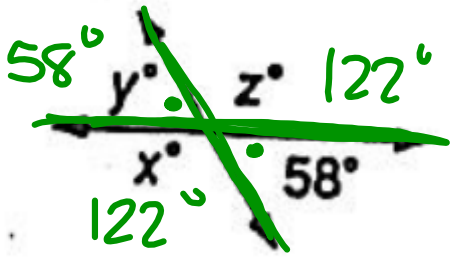

$x^\circ = 25^\circ$

nov. 25-09:30

g.

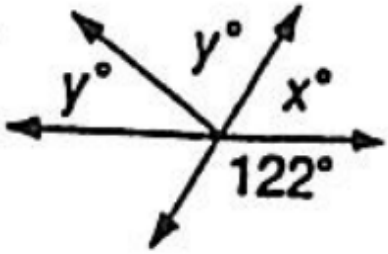

h.

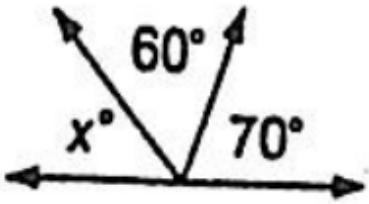

nov. 25-09:30

g.

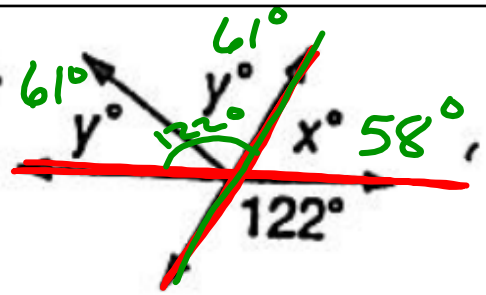

h.

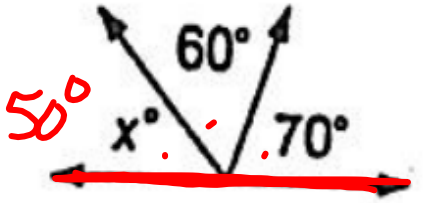

$= 180°$

$122° + x° = 180°$

$(58°)$

$x° = 50°$

nov. 25-09:30

i.

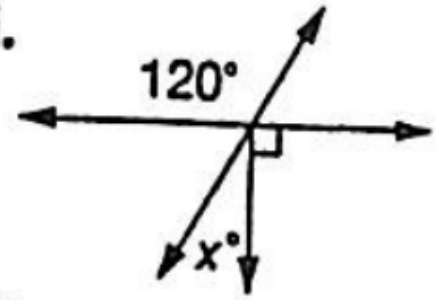

j.

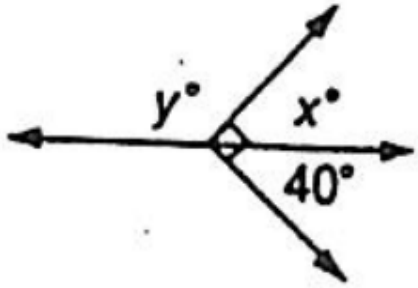

nov. 25-09:30

i.

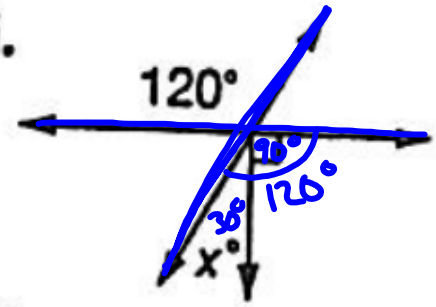

$120° = 90° + x°$

$x° = 30°$

j.

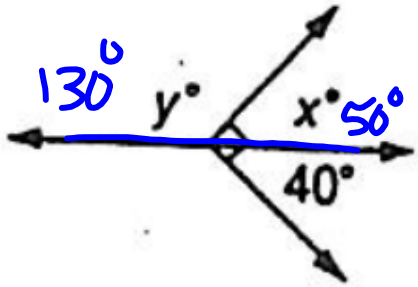

$x° = 50°$

$y° = 130°$

nov. 25-09:30

k.

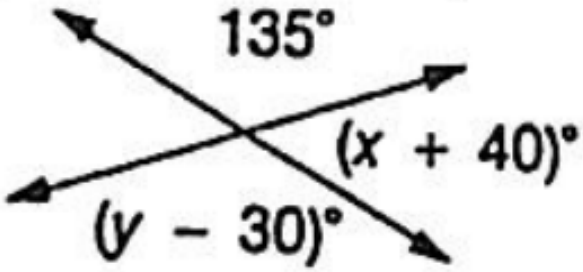

nov. 25-09:31

k.

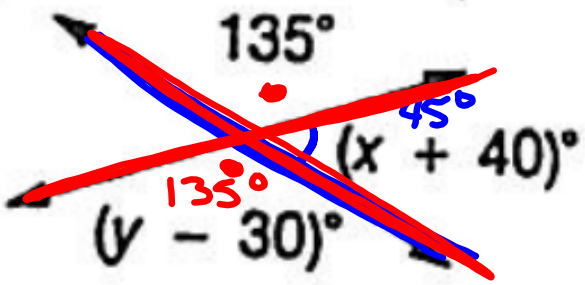

$45^\circ = x + 40$

$x = 5^\circ$

$135 = y - 30$

$135 = 165 - 30$

$y^\circ = 165^\circ$

nov. 25-09:31

l.

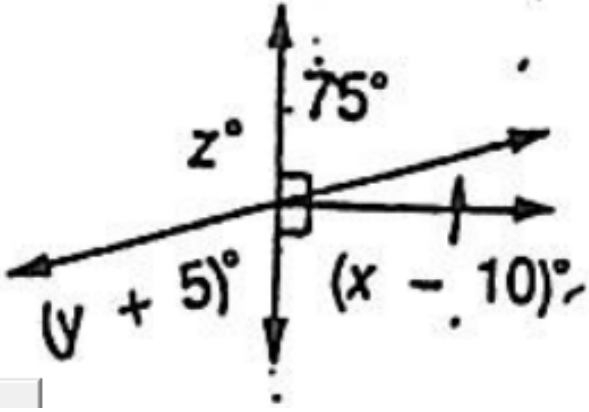

nov. 25-09:31

I.

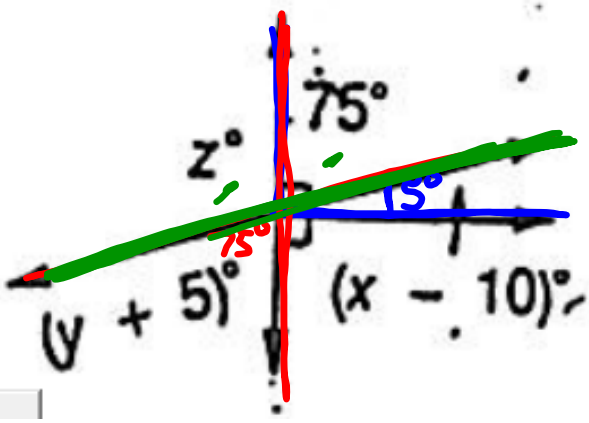

$75 + 15^\circ = 90$

$x - 10 = 15$

$x^\circ = 25^\circ$

$y + 5 = 75^\circ$

$70^\circ + 5^\circ = 75^\circ$

$y^\circ = 70^\circ$

$z^\circ = 105^\circ$

nov. 25-09:31

Question 4.

a) x = 18°
b) x = 116°
c) x = 138° et y = 42°
d) x = 50° et y = 40°
e) x = 25°
f) x = 122° et y = 58° et z = 122°
g) x = 58° et y = 61°
h) x = 50°
i) x = 30°
j) x = 50° et y = 130°
k) x = 5° et y = 165°
l) x = 25° et y = 70°

nov. 25-09:55

5. Calcule la mesure de l'angle inconnu.

a.

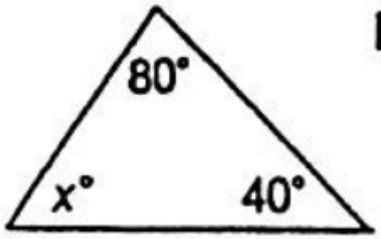

b.

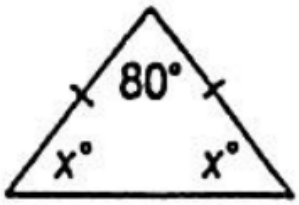

nov. 25-09:31

5. Calcule la mesure de l'angle inconnu.

a.

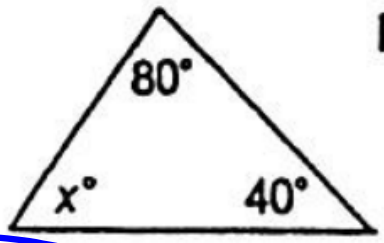

b.

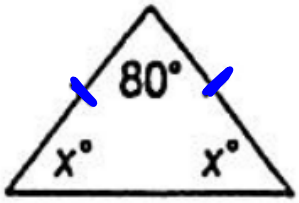

$x° = 60°$

Total : 180°

isocèles

$x + x = 100°$

$2x = 100$

$x = 50°$

nov. 25-09:31

c.

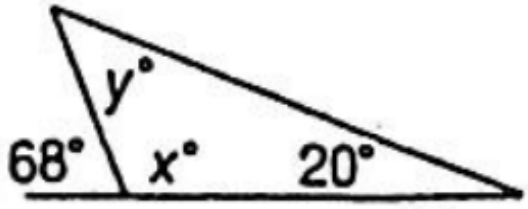

d.

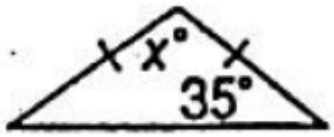

nov. 25-09:33

c.

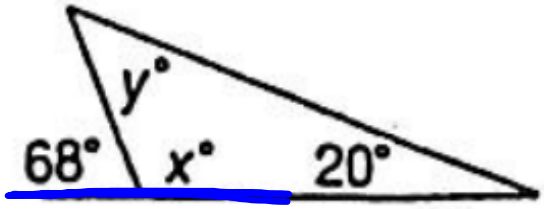

$x° = 112°$

$$\begin{array}{r} +20 \\ \hline 132 \end{array}$$

$y° = 48°$

d.

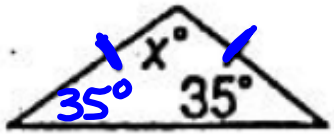

$x° = 110°$

triangle isocèles

nov. 25-09:33

e.

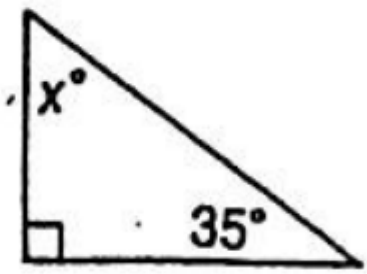

f.

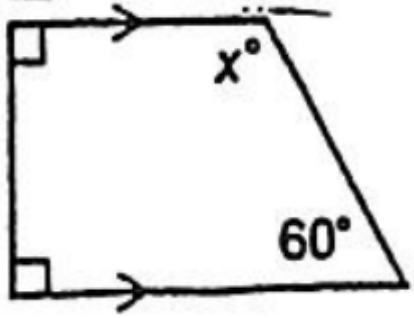

nov. 25-09:33

e.

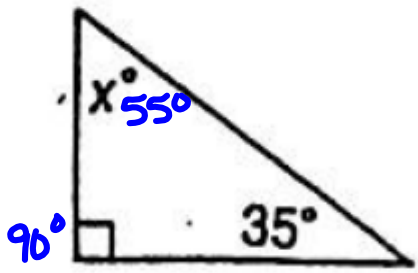

$x^\circ = 55^\circ$

f.

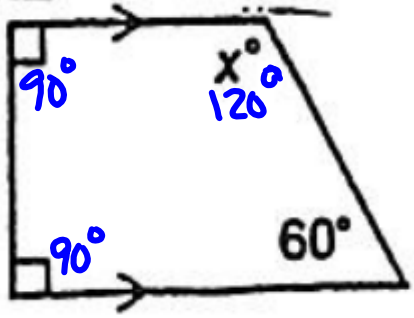

Total: 360°

$x^\circ = 120^\circ$

nov. 25-09:33

g.

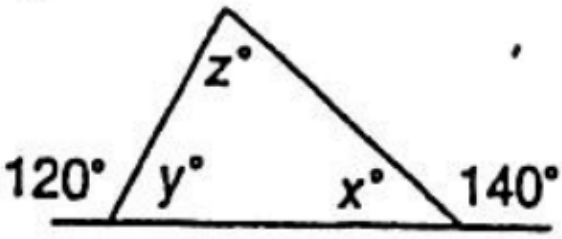

h.

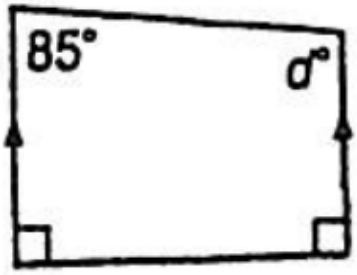

i.

nov. 25-09:34

g.

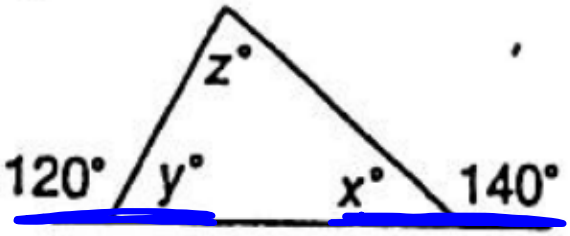

h.

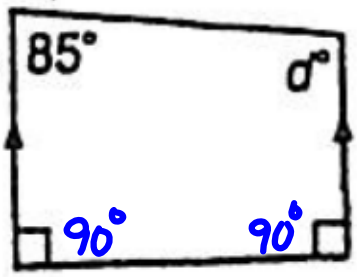

$x^\circ = 40^\circ$

$y^\circ = 60^\circ$

$z^\circ = 80^\circ$

$d^\circ = 95^\circ$

Total: 360°

nov. 25-09:34

i.

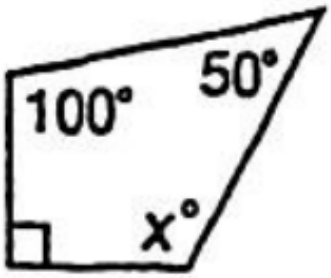

j.

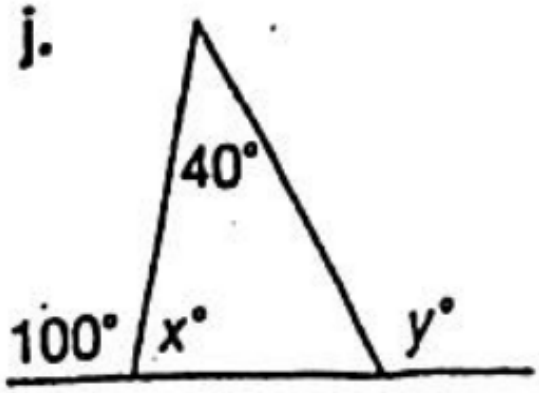

nov. 25-09:34

i.

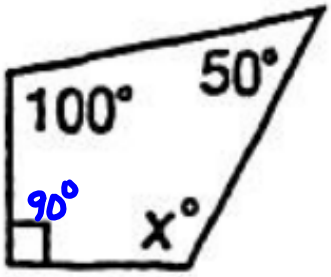

$x° = 120°$

Total: 360°

j.

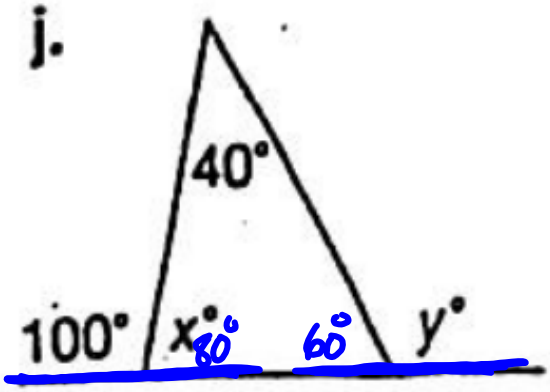

$x° = 80°$

$y° = 120°$

nov. 25-09:34

Question 5.

a) $x = 60^\circ$

b) $x = 50^\circ$

c) $x = 112^\circ$ et $y = 48^\circ$

d) $x = 110^\circ$

e) $x = 55^\circ$

f) $x = 120^\circ$

g) $x = 40^\circ$ et $y = 60^\circ$ et $z = 80^\circ$

h) $d = 95^\circ$

i) $x = 120^\circ$

j) $x = 80^\circ$ et $y = 120^\circ$

nov. 25-09:56